Volume of Cylinders

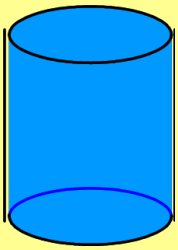

Label the height of the cylinder.

What shape is the base of a cylinder?

How do you find the area of the base?

So the formula for volume of a cylinder is....

Volume of Cylinders

$v = \pi r^2 h$

(Find the area of the circle and multiply it by the height)

Volume of a Cylinder

The formula for finding the volume of a cylinder is

Volume = $\pi r^2 h$

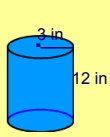

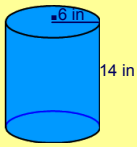

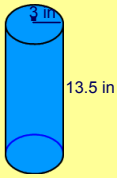

Find the volume of the following cylinders. Remember to express the answer in cubic measurement. Use 3.14 as the value for π.

Cylinders

The radius is 3 inches and the height is 5 inches.

Volume =

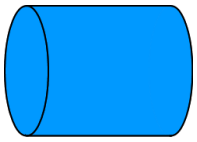

Find the volume of the following...

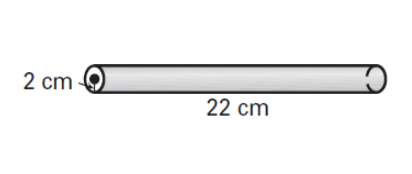

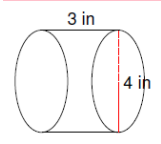

Exit Ticket: Find the volume of the following figures.

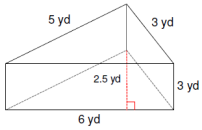

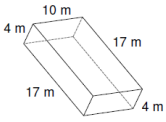

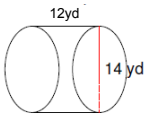

volume = π x r^2x h

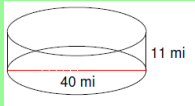

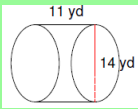